LG 1 Ver A

Name: _____ Student #:_____

Date:_____ T.A. #:_____

Mathematics 12 Pre-Calculus
LEARNING GUIDE 1 TEST – TRANSFORMATIONS PART A

/20

***Full marks will NOT be given for the final answer only.**

When using a calculator, you should provide a decimal answer that is correct **to at least two decimal places** (unless otherwise indicated). Such rounding should occur **only** in the final step of the solution.

1. Describe how the graph of $y = x^2$ compares to the graph of $y = x^2 + 3$. (1 mark)

UP 3

2.

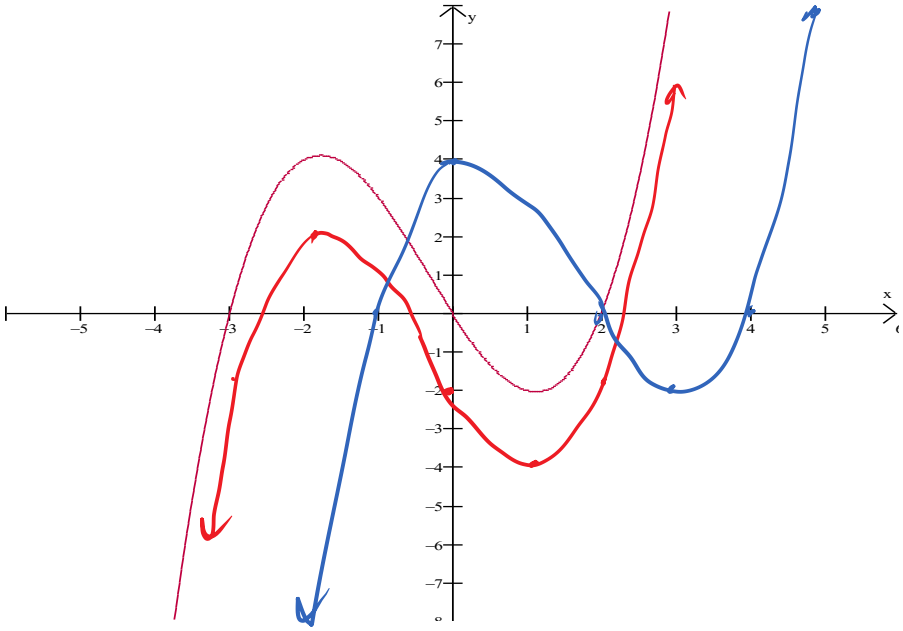

Using the graph of $y = f(x)$ below, sketch and label the graphs of: (2 marks)
   a) $f(x) - 2$
   b) $f(x - 2)$

/3

3. The graph of a function $y = f(x)$ is translated 4 units right and 6 units down. The equation of its image has the form $y = f(x - c) + d$. Determine the value of c and d. (2 marks)

c= 4

d= −6

4.

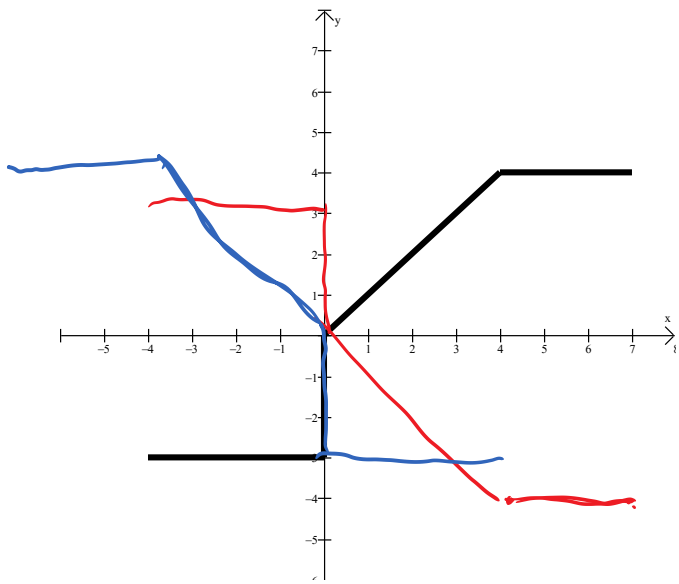

Given the graph of the function $y = f(x)$ below. Sketch and label the graphs of the following: (2 marks)
   a) $-f(x)$
   b) $f(-x)$

5. Describe what happens to the graph of a function if you make each change to its equation:
   a) replace y with $-y$. (1 mark each)

REFLECT IN THE X AXIS

   b) replace x with $x - 1$ and y with $y + 3$.

RIGHT 1 DOWN 3

/6

c) replace x with $1/3x$.

$\underbrace{\text{HORIZONTAL EXPANSION}}_{\text{HE}}$ $\underbrace{\text{BY A FACTOR OF 3.}}_{\text{B.A.F.O}}$

e) replace x with $-4x$ and y with $2y$

REFLECT IN THE y AXIS, HC BAFO $\frac{1}{4}$, VC BAFO $\frac{1}{2}$

6. Describe what happens to the equation of a function if you make each change to its graph:

a) reflect the graph in the x-axis. (1 mark each)

y IS REPLACED WITH $-y$

OR $y = -f(x)$

b) reflect the graph in both axis.

y IS REPLACED WITH $-y$ AND x IS REPLACED WITH $-x$.

OR $y = -f(-x)$

c) expand vertically by a factor of 4 and reflect in the y axis.

y IS REPLACED WITH $\frac{1}{4}y$ X IS REPLACED WITH $-x$

OR $y = 4f(-x)$

d) compress horizontally by a factor of 2/3.

X IS REPLACED WITH $\frac{3}{2}x$

OR $y = f(\frac{3}{2}x)$

/6

7.

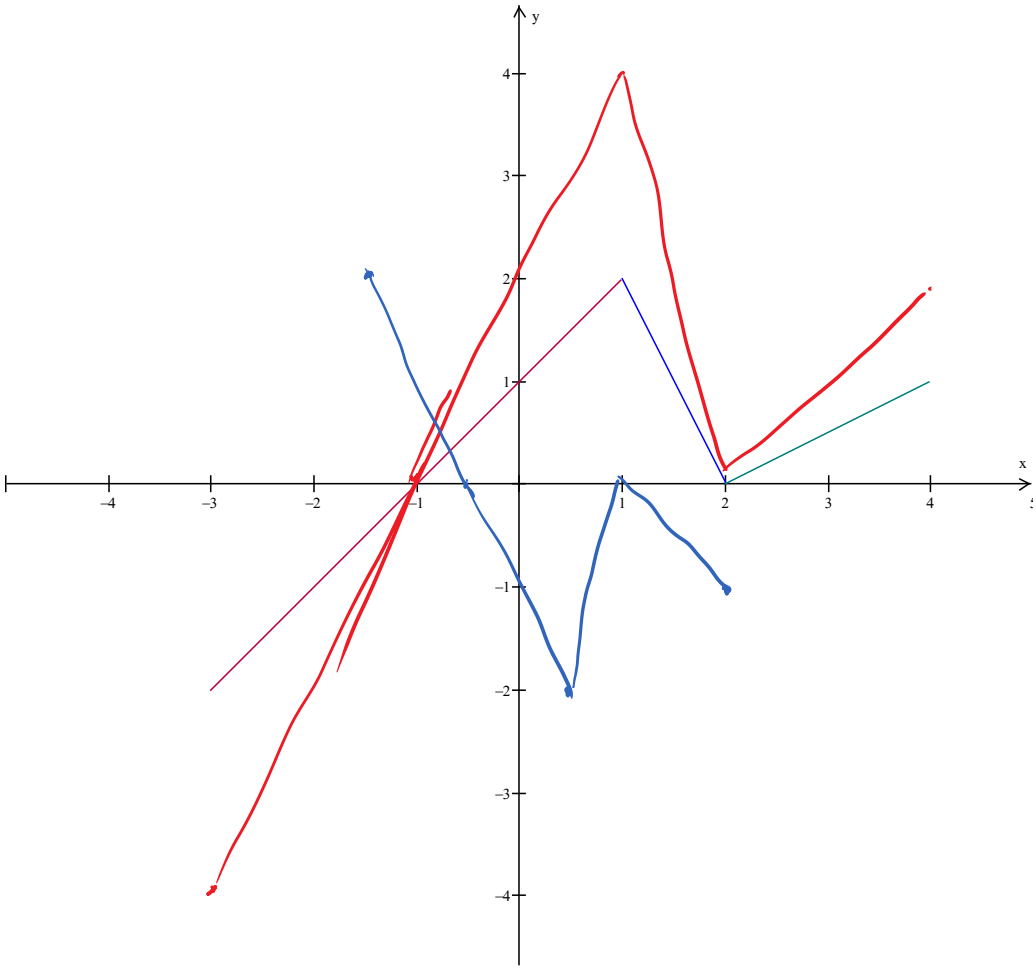

Given the graph of the function $y = f(x)$, sketch the graphs of:
   a) $y = 2f(x)$ (1 mark)
   b) $y = -f(2x)$ (2 marks)

8. Give the location of the invariant points: (2 marks)
   a) In the transformation you did in 7a.

   $(-1, 0)$ & $(2, 0)$

   b) In the transformation you did in 7b.

   NONE

/5